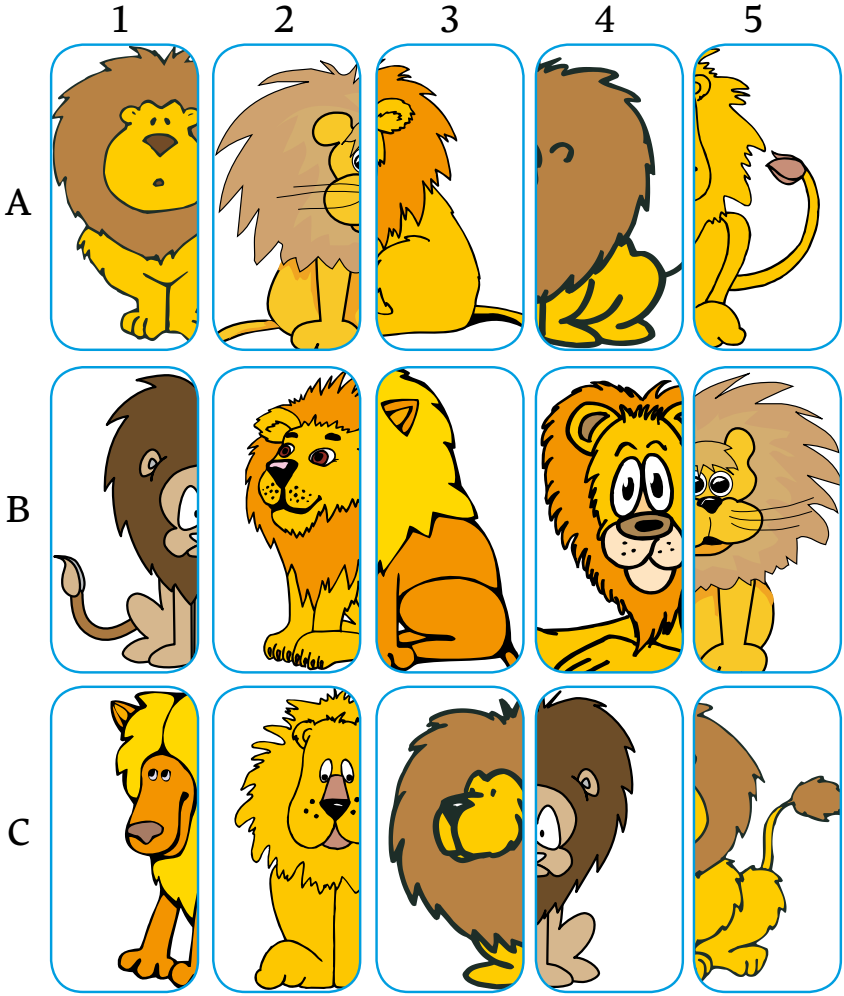

Které obrázky patří k sobě?
Jeden díl je navíc. Najdeš který?

1A+5C; 2A+5B; 3A+2B; 4A+3C; 5A+2C; 1B+4C; 3B+1C, 4B je navíc.